OCR
Oxford Cambridge and RSA

H

Thursday 4 June 2015 – Morning

GCSE MATHEMATICS A

A503/02 Unit C (Higher Tier)

Candidates answer on the Question Paper.

OCR supplied materials:
None

Other materials required:
- Scientific or graphical calculator
- Geometrical instruments
- Tracing paper (optional)

Duration: 2 hours

Candidate forename		Candidate surname	

Centre number						Candidate number				

INSTRUCTIONS TO CANDIDATES

- Write your name, centre number and candidate number in the boxes above. Please write clearly and in capital letters.
- Use black ink. HB pencil may be used for graphs and diagrams only.
- Answer **all** the questions.
- Read each question carefully. Make sure you know what you have to do before starting your answer.
- Your answers should be supported with appropriate working. Marks may be given for a correct method even if the answer is incorrect.
- Write your answer to each question in the space provided. Additional paper may be used if necessary but you must clearly show your candidate number, centre number and question number(s).
- Do **not** write in the bar codes.

INFORMATION FOR CANDIDATES

- The number of marks is given in brackets **[ ]** at the end of each question or part question.
- Your quality of written communication is assessed in questions marked with an asterisk (*).
- Use the π button on your calculator or take π to be 3.142 unless the question says otherwise.
- The total number of marks for this paper is **100**.
- This document consists of **20** pages. Any blank pages are indicated.

You are permitted to use a calculator for this paper

© OCR 2015 [F/600/3705]
DC (NH/SW) 111316/3
OCR is an exempt Charity

Formulae Sheet: Higher Tier

Area of trapezium $= \frac{1}{2}(a + b)h$

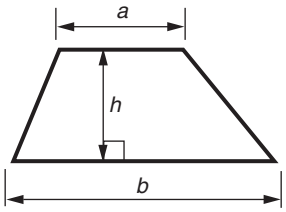

Volume of prism = (area of cross-section) × length

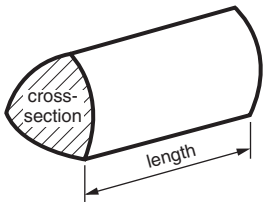

In any triangle *ABC*

Sine rule $\dfrac{a}{\sin A} = \dfrac{b}{\sin B} = \dfrac{c}{\sin C}$

Cosine rule $a^2 = b^2 + c^2 - 2bc\cos A$

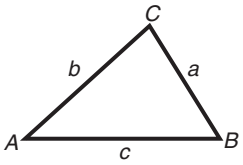

Area of triangle $= \frac{1}{2}ab\sin C$

Volume of sphere $= \frac{4}{3}\pi r^3$

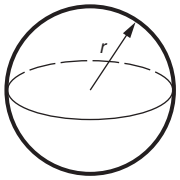

Surface area of sphere $= 4\pi r^2$

Volume of cone $= \frac{1}{3}\pi r^2 h$

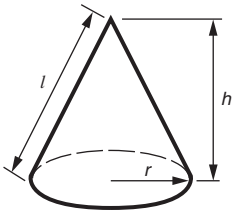

Curved surface area of cone $= \pi r l$

The Quadratic Equation

The solutions of $ax^2 + bx + c = 0$,
where $a \neq 0$, are given by

$$x = \frac{-b \pm \sqrt{(b^2 - 4ac)}}{2a}$$

PLEASE DO NOT WRITE ON THIS PAGE

© OCR 2015

Answer **all** the questions.

1 **(a)** At the supermarket, Sue bought 2.4 kg of apples and 1.9 kg of oranges.

She paid for these with a £20 note and received £12.66 change.

Given that the apples cost £1.95 per kilogram, work out the cost per kilogram of the oranges.

(a) £ ..... per kilogram **[3]**

(b) In a survey of 209 people at the supermarket, 83% said that the fruit being sold was of excellent quality.

How many of the 209 people could have said that the fruit was of excellent quality?

(b) ..... **[3]**

© OCR 2015

2 Tom takes a counter, at random, from a bag of counters.

He records the colour of the counter and replaces it into the bag.

He does this 2000 times.

The table below shows his results.

Colour of counter	Red	Blue	Yellow
Number of times	653	509	838

(a) Can Tom be certain that there are only red, blue and yellow counters in the bag?

Give a reason to support your answer.

..... because .....

..... **[1]**

(b) Tom is now told that there are only red, blue and yellow counters in the bag.

(i) Complete the relative frequency table below.

Give each of your answers as a decimal.

Colour of counter	Red	Blue	Yellow
Relative frequency			

[2]

(ii) Explain why these relative frequencies are reasonable estimates of the probabilities of randomly choosing the different colours of counters from the bag.

.....

..... **[1]**

© OCR 2015

(iii) Tom chooses another counter from the bag at random.

Work out an estimate of the probability that it is either red or blue.

(b)(iii) ..... **[2]**

(iv) There are 24 counters altogether in the bag.

Work out an estimate of the number of yellow counters.

(iv) ..... **[2]**

© OCR 2015

3

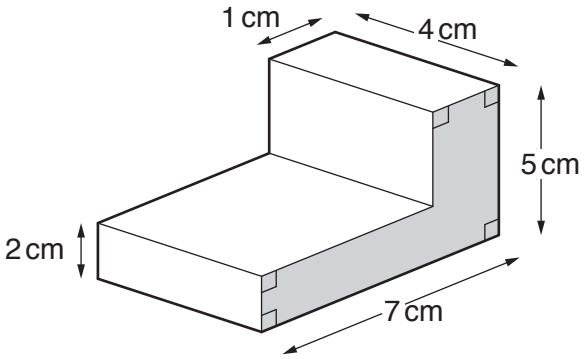

This solid shape is a prism.

Not to scale

(a) Show that the area of the shaded face of the solid is 17 cm^2. **[2]**

(b) Work out the **total** surface area of the solid.

(b) ..... cm^2 **[3]**

© OCR 2015

4 The equation $x^3 - 4x - 1 = 30$ has a solution between 3 and 4.

Use trial and improvement to find this solution correct to one decimal place.

Show all your trials and their outcomes.

..... **[4]**

© OCR 2015

5 **(a)** Simplify fully.

$$2x + 8y - 7 + x - 4y + 2$$

(a) ..... **[3]**

(b) Simplify fully.

$$\frac{15xy}{10y^2}$$

(b) ..... **[2]**

(c) Factorise fully.

$$4x^2 + 10xy$$

(c) ..... **[2]**

© OCR 2015

6 **(a)** 25 g of sweets are taken from a 1 kg jar of sweets.

What fraction of the jar of sweets has been taken?

Give your answer as a fraction in its simplest form.

(a) ..... **[2]**

(b) Pam has two cats, Tibbs and Fluff.
Tibbs is fed $\frac{1}{4}$ of a tin of cat food, 3 times a day.
Fluff is fed $\frac{1}{3}$ of a tin of cat food, 2 times a day.
Pam has 13 tins of cat food.

How many days will the cat food last?

(b) ..... **[4]**

© OCR 2015

7 Mrs Spencer goes to town by car, bus or taxi.

The probability she goes to town by car is 0.67.

The probability she goes to town by bus is 0.28.

Calculate the probability that Mrs Spencer goes to town by taxi.

..... **[2]**

8 **(a)** Multiply out and simplify fully.

$$2(5x + 7) - 3(x - 4)$$

(a) ..... **[3]**

(b) Multiply out and simplify fully.

$$(3x - 4)(2x + 1)$$

(b) ..... **[3]**

© OCR 2015

9

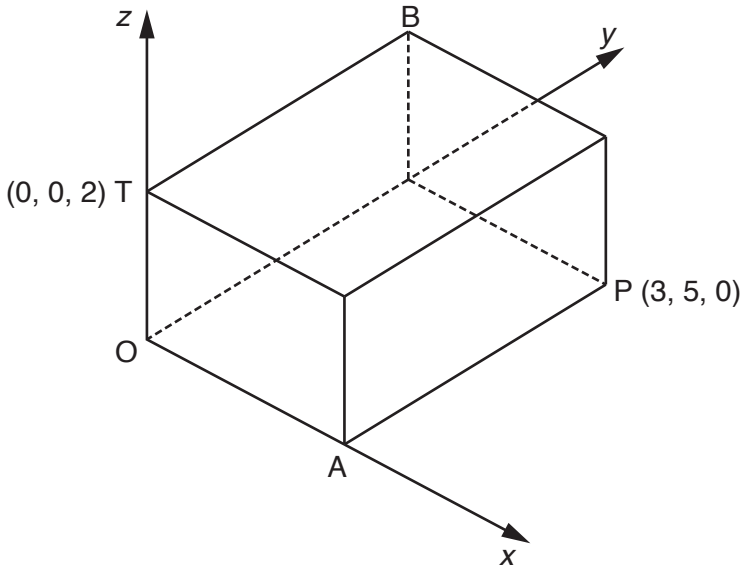

The diagram shows a cuboid.

O is the origin, P is the point (3, 5, 0) and T is the point (0, 0, 2).

(a) Write down the coordinates of

(i) A,

(a)(i) (....., ..., ...) **[1]**

(ii) B.

(ii) (....., ..., ...) **[1]**

(b) One unit on the grid is 1 cm.

Work out the length PT.

(b) ..... cm **[3]**

© OCR 2015

10

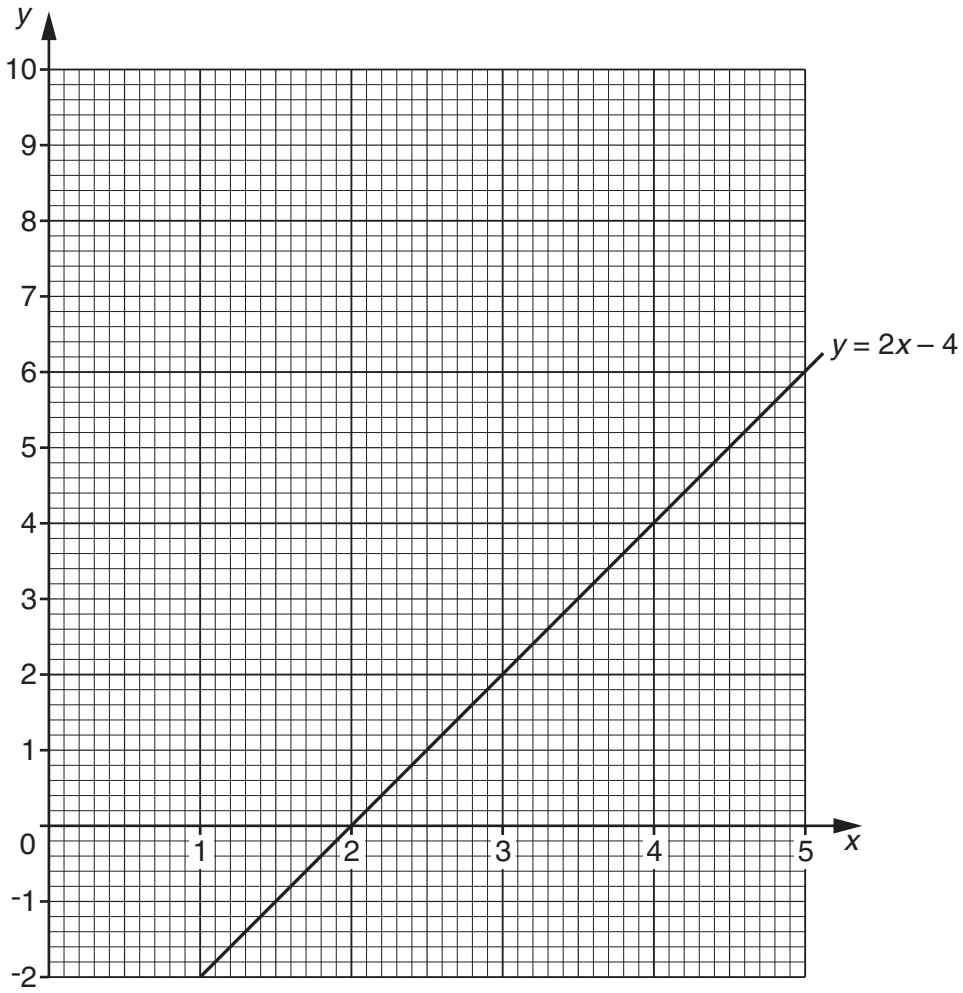

The grid shows the graph of $y = 2x - 4$.

(a) Complete the table for $y = x^2 - 4x + 3$.

x	0	1	2	3	4	5
y	3	0		0	3	

[2]

(b) On the grid, draw the graph of $y = x^2 - 4x + 3$ for $0 \leqslant x \leqslant 5$. **[2]**

(c) Use your graphs to solve these simultaneous equations.

$y = 2x - 4$

$y = x^2 - 4x + 3$

(c) x = ... y = ...

x = ... y = ... **[2]**

© OCR 2015

11 Ahmed is playing a game with two unbiased five-sided spinners, each numbered 1 to 5.

He spins the two spinners.

(a)

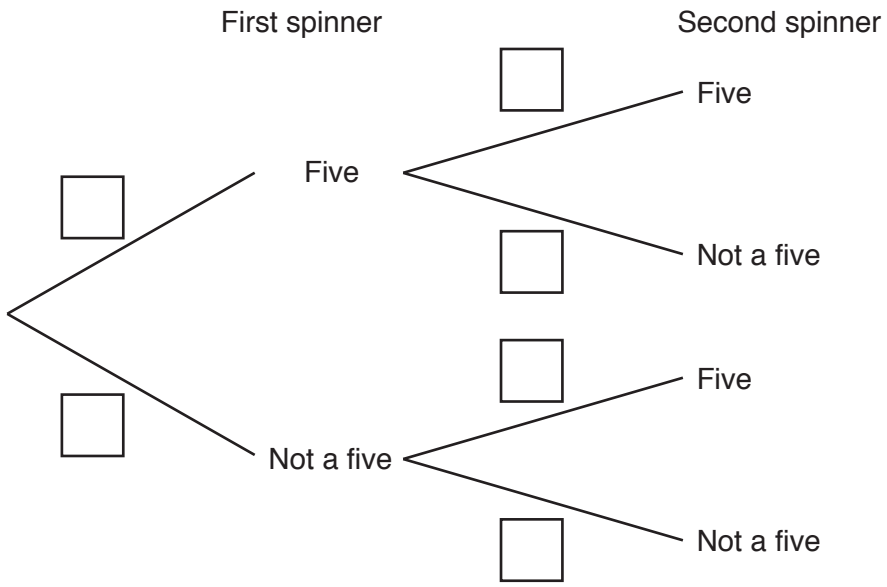

Complete the tree diagram.

[3]

(b) Ahmed needs **exactly one** of the two spinners to show 5 to win the game.

Calculate the probability that Ahmed wins the game.

(b) ..... **[3]**

© OCR 2015

12

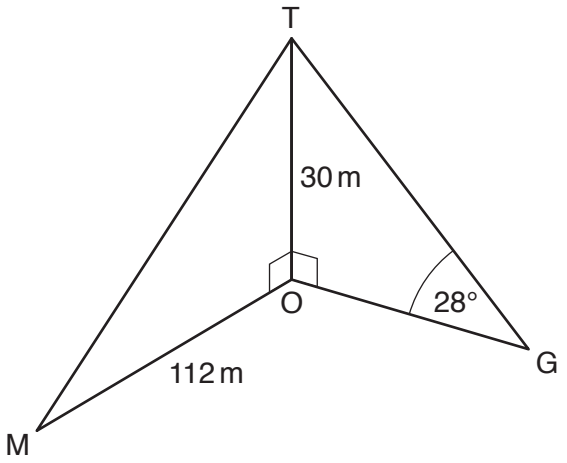

* A vertical mobile phone mast, OT, is 30 m tall.

The diagram shows two of the straight wires, MT and GT, that support the mast.

M, G and O are all on horizontal ground.

The angle of elevation of the top of the mast, T, from G is 28°.

M is 112 m from O.

What **total** length of wire has been used for MT and GT?

..... m **[6]**

© OCR 2015

13 **(a)** When 7.2×10^{-10} is written as an ordinary number, how many zeros are there **after** the decimal point?

(a) ..... **[1]**

(b) Work out.

$$(1.6 \times 10^4)^2$$

Write your answer in standard form.

(b) ..... **[2]**

14 **(a)** Factorise.

$$x^2 + 2x - 15$$

(a) ..... **[2]**

(b) Hence solve this equation.

$$x^2 + 2x - 15 = 0$$

(b) ..... **[1]**

(c) Simplify fully.

$$\frac{x^2 + 2x - 15}{x^2 - 9}$$

(c) ..... **[2]**

© OCR 2015

15

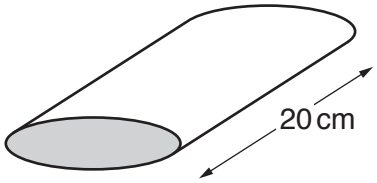

(a) An oil can is a prism 20 cm long.

When full, the can contains 1.2 litres of oil.

Calculate the area of the end of the oil can, shown shaded.

(a) ..... cm^2 **[3]**

(b)

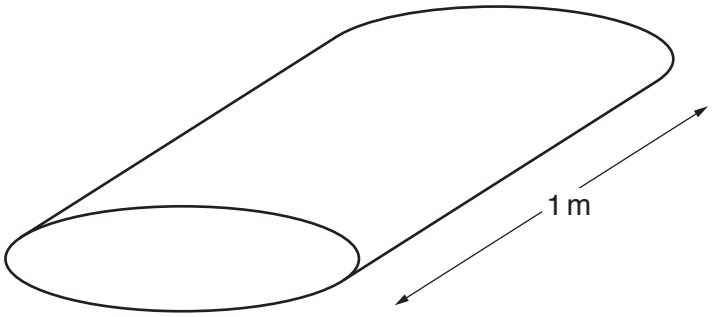

An oil drum, of length 1 m, is an enlargement of the oil can.

(i) Calculate the area of the end of the oil drum.

(b)(i) ..... cm^2 **[3]**

(ii) Calculate the volume of oil in the drum when full.

(ii) ..... litres **[2]**

© OCR 2015

16 The number of bacteria present in a culture is observed.

This number of bacteria, N, is given by the formula

$$N = 15\,000 \times 2^{-t}$$

where t is the time, in hours, after the observation starts.

(a) How many bacteria are present 3 hours after the observation starts?

(a) ..... **[1]**

(b) After how many hours from the start of the observation will the bacteria have disappeared? That is, after how many hours will the number of bacteria first fall below 1?

(b) ..... hours **[2]**

17 Multiply out and simplify fully.

$$(3+\sqrt{7})(4+\sqrt{7})$$

You must show your working.

..... **[2]**

© OCR 2015

18

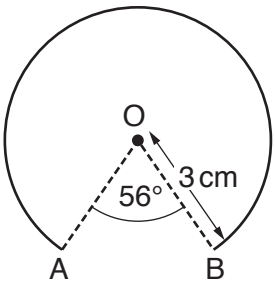

A bracelet is made from a length of gold wire, bent to form an arc of a circle.

O is the centre of this circle.

Radii OA and OB are 3 cm.

Angle AOB is 56°.

Not to scale

Calculate the length of gold wire used to form the bracelet.

..... cm **[3]**

19 A lift can safely take a total weight of 600 kg, correct to the nearest 10 kg.

Can you be certain that eight people, each of weight 75 kg correct to the nearest kg, can safely travel in the lift?

Show how you decide. **[3]**

© OCR 2015

20 Solve these simultaneous equations algebraically.

$$y = 2x - 4$$

$$y = x^2 - 4x + 3$$

Give your answers correct to 2 decimal places.

$x =$ ..... $y =$ .....

$x =$ ..... $y =$ ..... **[6]**

END OF QUESTION PAPER

© OCR 2015

PLEASE DO NOT WRITE ON THIS PAGE

OCR
Oxford Cambridge and RSA

Copyright Information

OCR is committed to seeking permission to reproduce all third-party content that it uses in its assessment materials. OCR has attempted to identify and contact all copyright holders whose work is used in this paper. To avoid the issue of disclosure of answer-related information to candidates, all copyright acknowledgements are reproduced in the OCR Copyright Acknowledgements Booklet. This is produced for each series of examinations and is freely available to download from our public website (www.ocr.org.uk) after the live examination series.

If OCR has unwittingly failed to correctly acknowledge or clear any third-party content in this assessment material, OCR will be happy to correct its mistake at the earliest possible opportunity.

For queries or further information please contact the Copyright Team, First Floor, 9 Hills Road, Cambridge CB2 1GE.

OCR is part of the Cambridge Assessment Group; Cambridge Assessment is the brand name of University of Cambridge Local Examinations Syndicate (UCLES), which is itself a department of the University of Cambridge.

© OCR 2015